Deeksha Vedantu

MATHEMATICS QUESTION PAPER

2023

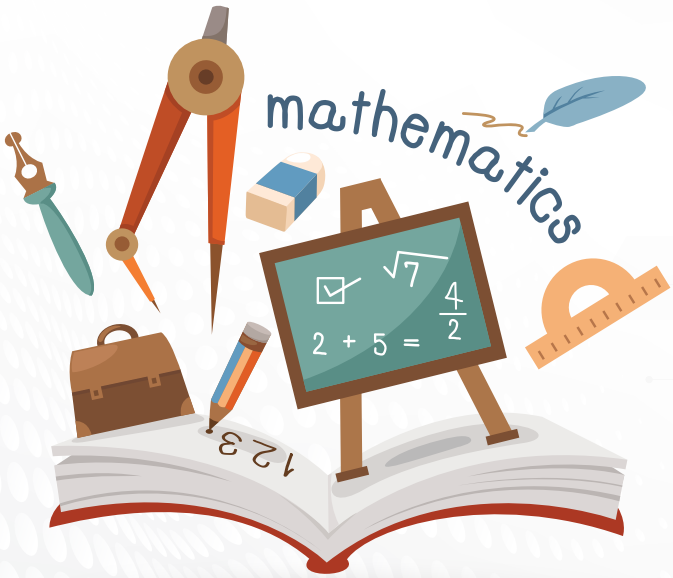

MATHEMATICS

WHERE SCIENCE MEETS THE MIRACLE OF LIFE

MORE Resources?

Physics Click HERE

Chemistry Click HERE

Maths Click HERE

Biology Click HERE

EXPLORE dSAT

Aptitude Tests

Career Orientation

One on One Counselling

Career Assessment

1800-102-4109

SCAN here

Series WX1YZ/1 **SET~1**

प्रश्न-पत्र कोड
Q.P. Code **30/1/1**

रोल नं.
Roll No.

परीक्षार्थी प्रश्न-पत्र कोड को उत्तर-पुस्तिका के मुख-पृष्ठ पर अवश्य लिखें ।
Candidates must write the Q.P. Code on the title page of the answer-book.

गणित (मानक) – सैद्धान्तिक

MATHEMATICS (Standard) – Theory

निर्धारित समय : 3 घण्टे — अधिकतम अंक : 80
Time allowed : 3 hours — Maximum Marks : 80

नोट / NOTE :

(i) कृपया जाँच कर लें कि इस प्रश्न-पत्र में मुद्रित पृष्ठ 23 हैं ।
Please check that this question paper contains 23 printed pages.

(ii) प्रश्न-पत्र में दाहिने हाथ की ओर दिए गए प्रश्न-पत्र कोड को परीक्षार्थी उत्तर-पुस्तिका के मुख-पृष्ठ पर लिखें ।
Q.P. Code given on the right hand side of the question paper should be written on the title page of the answer-book by the candidate.

(iii) कृपया जाँच कर लें कि इस प्रश्न-पत्र में 38 प्रश्न हैं ।
Please check that this question paper contains 38 questions.

(iv) **कृपया प्रश्न का उत्तर लिखना शुरू करने से पहले, उत्तर-पुस्तिका में प्रश्न का क्रमांक अवश्य लिखें ।**
Please write down the serial number of the question in the answer-book before attempting it.

(v) इस प्रश्न-पत्र को पढ़ने के लिए 15 मिनट का समय दिया गया है । प्रश्न-पत्र का वितरण पूर्वाह्न में 10.15 बजे किया जाएगा । 10.15 बजे से 10.30 बजे तक परीक्षार्थी केवल प्रश्न-पत्र को पढ़ेंगे और इस अवधि के दौरान वे उत्तर-पुस्तिका पर कोई उत्तर नहीं लिखेंगे ।
15 minute time has been allotted to read this question paper. The question paper will be distributed at 10.15 a.m. From 10.15 a.m. to 10.30 a.m., the candidates will read the question paper only and will not write any answer on the answer-book during this period.

NURTURING SUCCESS OF EVERY CHILD WWW.DEEKSHALEARNING.COM

General Instructions :

Read the following instructions carefully and follow them :

(i) *This question paper contains **38** questions. **All** questions are compulsory.*

(ii) *This Question Paper is divided into **FIVE** Sections – **Section A, B, C, D** and **E**.*

(iii) *In Section–**A** question number **1** to **18** are Multiple Choice Questions (MCQs) and question number **19** & **20** are Assertion-Reason based questions of **1** mark each.*

(iv) *In Section–**B** question number **21** to **25** are Very Short-Answer-I (SA-I) type questions of **2** marks each.*

(v) *In Section–**C** question number **26** to **31** are Short Answer-II (SA-II) type questions carrying **3** marks each.*

(vi) *In Section–**D** question number **32** to **35** are Long Answer (LA) type questions carrying **5** marks each.*

(vii) *In Section–**E** question number **36** to **38** are Case Study / Passage based integrated units of assessment questions carrying **4** marks each. Internal choice is provided in **2** marks question in each case-study.*

(viii) *There is no overall choice. However, an internal choice has been provided in 2 questions in Section–**B**, 2 questions in Section–**C**, 2 questions in Section–**D** and 3 question in Section–**E**.*

(ix) *Draw neat figures wherever required. Take $\pi = \frac{22}{7}$ wherever required if not stated.*

(x) *Use of calculator is NOT allowed.*

NURTURING SUCCESS OF EVERY CHILD WWW.DEEKSHALEARNING.COM

SECTION – A

(Multiple Choice Questions)

Each question is of **1** mark.

1.

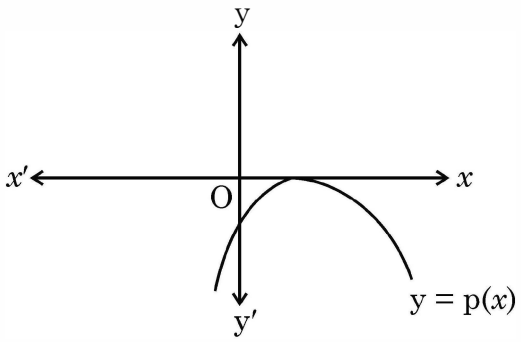

The graph of y = p(x) is given, for a polynomial p(x). The number of zeroes of p(x) from the graph is

(A) 3 (B) 1

(C) 2 (D) 0

2. The value of k for which the pair of equations kx = y + 2 and 6x = 2y + 3 has infinitely many solutions,

(A) is k = 3 (B) does not exist

(C) is k = –3 (D) is k = 4

3. If p – 1, p + 1 and 2p + 3 are in A.P., then the value of p is

(A) –2 (B) 4

(C) 0 (D) 2

4. In what ratio, does x-axis divide the line segment joining the points A(3, 6) and B(–12, –3) ?

(A) 1 : 2 (B) 1 : 4

(C) 4 : 1 (D) 2 : 1

NURTURING SUCCESS OF EVERY CHILD WWW.DEEKSHALEARNING.COM

5.

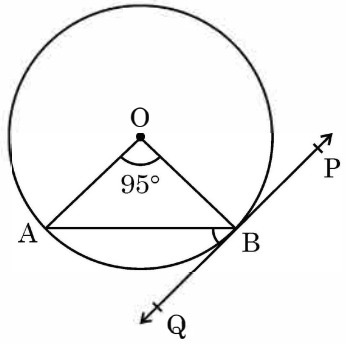

In the given figure, PQ is tangent to the circle centred at O. If $\angle AOB = 95^\circ$, then the measure of $\angle ABQ$ will be

(A) 47.5° (B) 42.5°
(C) 85° (D) 95°

6. If $2 \tan A = 3$, then the value of $\dfrac{4 \sin A + 3 \cos A}{4 \sin A - 3 \cos A}$ is

(A) $\dfrac{7}{\sqrt{13}}$ (B) $\dfrac{1}{\sqrt{13}}$
(C) 3 (D) does not exist

7. If α, β are the zeroes of a polynomial $p(x) = x^2 + x - 1$, then $\dfrac{1}{\alpha} + \dfrac{1}{\beta}$ equals to

(A) 1 (B) 2
(C) -1 (D) $\dfrac{-1}{2}$

8. The least positive value of k, for which the quadratic equation $2x^2 + kx - 4 = 0$ has rational roots, is

(A) $\pm 2\sqrt{2}$ (B) 2
(C) ± 2 (D) $\sqrt{2}$

9. $\left[\dfrac{3}{4}\tan^2 30^\circ - \sec^2 45^\circ + \sin^2 60^\circ\right]$ is equal to

(A) -1 (B) $\dfrac{5}{6}$
(C) $\dfrac{-3}{2}$ (D) $\dfrac{1}{6}$

10. Curved surface area of a cylinder of height 5 cm is 94.2 cm^2. Radius of the cylinder is (Take $\pi = 3.14$)

(A) 2 cm (B) 3 cm
(C) 2.9 cm (D) 6 cm

NURTURING SUCCESS OF EVERY CHILD WWW.DEEKSHALEARNING.COM

11. The distribution below gives the marks obtained by 80 students on a test :

Marks	Less than 10	Less than 20	Less than 30	Less than 40	Less than 50	Less than 60
Number of Students	3	12	27	57	75	80

The modal class of this distribution is :

(A) 10 – 20 (B) 20 – 30

(C) 30 – 40 (D) 50 – 60

12. The curved surface area of a cone having height 24 cm and radius 7 cm, is

(A) 528 cm^2 (B) 1056 cm^2

(C) 550 cm^2 (D) 500 cm^2

13. The distance between the points $(0, 2\sqrt{5})$ and $(-2\sqrt{5}, 0)$ is

(A) $2\sqrt{10}$ units (B) $4\sqrt{10}$ units

(C) $2\sqrt{20}$ units (D) 0

14. Which of the following is a quadratic polynomial having zeroes $\frac{-2}{3}$ and $\frac{2}{3}$?

(A) $4x^2 - 9$ (B) $\frac{4}{9}(9x^2 + 4)$

(C) $x^2 + \frac{9}{4}$ (D) $5(9x^2 - 4)$

15. If the value of each observation of a statistical data is increased by 3, then the mean of the data

(A) remains unchanged (B) increases by 3

(C) increases by 6 (D) increases by 3n

16. Probability of happening of an event is denoted by p and probability of non-happening of the event is denoted by q. Relation between p and q is

(A) p + q = 1 (B) p = 1, q = 1

(C) p = q – 1 (D) p + q + 1 = 0

NURTURING SUCCESS OF EVERY CHILD WWW.DEEKSHALEARNING.COM

17. A girl calculates that the probability of her winning the first prize in a lottery is 0.08. If 6000 tickets are sold, how many tickets has she bought ?
(A) 40 (B) 240
(C) 480 (D) 750

18. In a group of 20 people, 5 can't swim. If one person is selected at random, then the probability that he/she can swim, is
(A) $\frac{3}{4}$ (B) $\frac{1}{3}$
(C) 1 (D) $\frac{1}{4}$

Assertion-Reason Type Questions

In Question **19** and **20**, an **Assertion (A)** statement is followed by a statement of **Reason (R)**. Select the correct option out of the following :
(A) Both Assertion (A) and Reason (R) are true and Reason (R) is the correct explanation of Assertion (A).
(B) Both Assertion (A) and Reason (R) are true but Reason (R) is not the correct explanation of Assertion (A).
(C) Assertion (A) is true but Reason (R) is false.
(D) Assertion (A) is false but Reason (R) is true.

19. **Assertion (A) :** Point P(0, 2) is the point of intersection of y-axis with the line $3x + 2y = 4$.
Reason (R) : The distance of point P(0, 2) from x-axis is 2 units.

20.

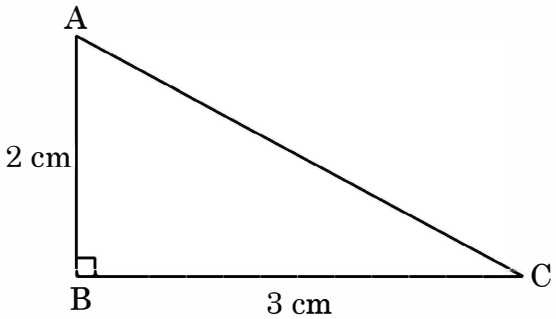

Assertion (A) : The perimeter of ΔABC is a rational number.
Reason (R) : The sum of the squares of two rational numbers is always rational.

SECTION – B

(This section comprises of Very Short Answer (SA-I) type questions. Every question is of 2 marks.)

21. (a) Solve the pair of equations $x = 3$ and $y = -4$ graphically.

OR

(b) Using graphical method, find whether following system of linear equations is consistent or not :

$x = 0$ and $y = -7$

22.

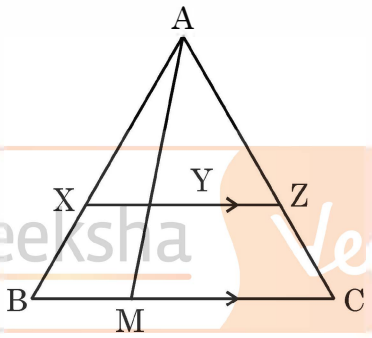

In the given figure, XZ is parallel to BC. AZ = 3 cm, ZC = 2 cm, BM = 3 cm and MC = 5 cm. Find the length of XY.

23. (a) If $\sin\theta + \cos\theta = \sqrt{3}$, then find the value of $\sin\theta \cdot \cos\theta$.

OR

(b) If $\sin\alpha = \frac{1}{\sqrt{2}}$ and $\cot\beta = \sqrt{3}$, then find the value of $\operatorname{cosec}\alpha + \operatorname{cosec}\beta$.

24. Find the greatest number which divides 85 and 72 leaving remainders 1 and 2 respectively.

25. A bag contains 4 red, 3 blue and 2 yellow balls. One ball is drawn at random from the bag. Find the probability that drawn ball is (i) red (ii) yellow.

SECTION – C

(This section comprises of Short Answer (SA-II) type questions of 3 marks each.)

26. Half of the difference between two numbers is 2. The sum of the greater number and twice the smaller number is 13. Find the numbers.

27. Prove that $\sqrt{5}$ is an irrational number.

28. If (–5, 3) and (5, 3) are two vertices of an equilateral triangle, then find co-ordinates of the third vertex, given that origin lies inside the triangle. (Take $\sqrt{3} = 1.7$)

29.

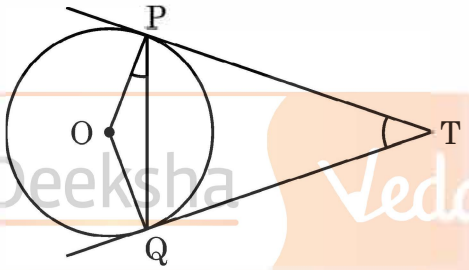

(a) Two tangents TP and TQ are drawn to a circle with centre O from an external point T. Prove that $\angle PTQ = 2\angle OPQ$.

OR

(b)

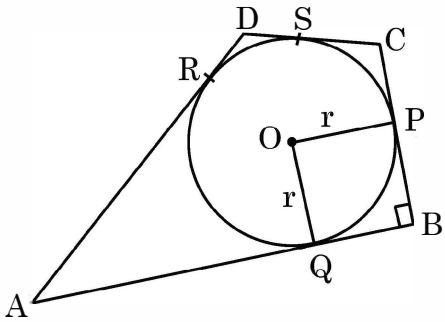

In the given figure, a circle is inscribed in a quadrilateral ABCD in which $\angle B = 90^\circ$. If AD = 17 cm, AB = 20 cm and DS = 3 cm, then find the radius of the circle.

30. Prove that : $\dfrac{\tan\theta + \sec\theta - 1}{\tan\theta - \sec\theta + 1} = \dfrac{1 + \sin\theta}{\cos\theta}$

NURTURING SUCCESS OF EVERY CHILD WWW.DEEKSHALEARNING.COM

31. (a) A room is in the form of cylinder surmounted by a hemi-spherical dome. The base radius of hemisphere is one-half the height of cylindrical part. Find total height of the room if it contains $\left(\frac{1408}{21}\right)$ m^3 of air. $\left(\text{Take } \pi = \frac{22}{7}\right)$

OR

(b)

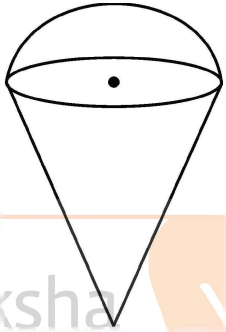

An empty cone is of radius 3 cm and height 12 cm. Ice-cream is filled in it so that lower part of the cone which is $\left(\frac{1}{6}\right)^{th}$ of the volume of the cone is unfilled but hemisphere is formed on the top. Find volume of the ice-cream. (Take $\pi = 3.14$)

SECTION – D

(This section comprises of Long Answer (LA) type questions of 5 marks each.)

32. If a line is drawn parallel to one side of a triangle to intersect the other two sides at distinct points, prove that the other two sides are divided in the same ratio.

33. (a) The angle of elevation of the top of a tower 24 m high from the foot of another tower in the same plane is 60°. The angle of elevation of the top of second tower from the foot of the first tower is 30°. Find the distance between two towers and the height of the other tower. Also, find the length of the wire attached to the tops of both the towers.

OR

(b) A spherical balloon of radius r subtends an angle of 60° at the eye of an observer. If the angle of elevation of its centre is 45° from the same point, then prove that height of the centre of the balloon is $\sqrt{2}$ times its radius.

NURTURING SUCCESS OF EVERY CHILD WWW.DEEKSHALEARNING.COM

34. A chord of a circle of radius 14 cm subtends an angle of 60° at the centre. Find the area of the corresponding minor segment of the circle. Also find the area of the major segment of the circle.

35. (a) The ratio of the 11th term to 17th term of an A.P. is 3 : 4. Find the ratio of 5th term to 21st term of the same A.P. Also, find the ratio of the sum of first 5 terms to that of first 21 terms.

OR

(b)

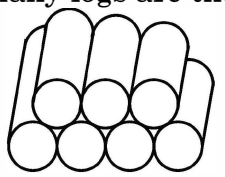

250 logs are stacked in the following manner :
22 logs in the bottom row, 21 in the next row, 20 in the row next to it and so on (as shown by an example). In how many rows, are the 250 logs placed and how many logs are there in the top row ?

(Example)

SECTION – E

(In this section, there are 3 case study/passage based questions. Each question is of 4 marks.)

Case Study

36.

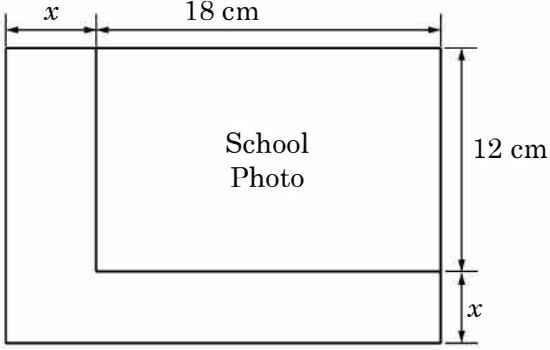

While designing the school year book, a teacher asked the student that the length and width of a particular photo is increased by x units each to double the area of the photo. The original photo is 18 cm long and 12 cm wide.

Based on the above information, answer the following questions :

(I) Write an algebraic equation depicting the above information. **1**

(II) Write the corresponding quadratic equation in standard form. **1**

(III) What should be the new dimensions of the enlarged photo ? **2**

OR

Can any rational value of x make the new area equal to 220 cm^2 ?

NURTURING SUCCESS OF EVERY CHILD WWW.DEEKSHALEARNING.COM

37. India meteorological department observes seasonal and annual rainfall every year in different sub-divisions of our country.

It helps them to compare and analyse the results. The table given below shows sub-division wise seasonal (monsoon) rainfall (mm) in 2018 :

Rainfall (mm)	Number of Sub-divisions
200-400	2
400-600	4
600-800	7
800-1000	4
1000-1200	2
1200-1400	3
1400-1600	1
1600-1800	1

Based on the above information, answer the following questions :

(I) Write the modal class. **1**

(II) Find the median of the given data. **2**

OR

Find the mean rainfall in this season.

(III) If sub-division having at least 1000 mm rainfall during monsoon season, is considered good rainfall sub-division, then how many sub-divisions had good rainfall ? **1**

NURTURING SUCCESS OF EVERY CHILD WWW.DEEKSHALEARNING.COM

38.

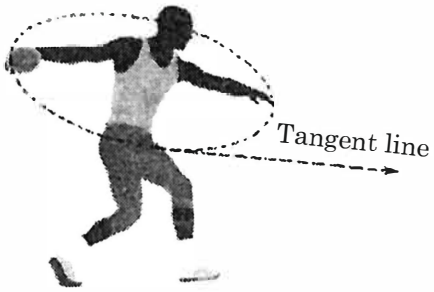

The discus throw is an event in which an athlete attempts to throw a discus. The athlete spins anti-clockwise around one and a half times through a circle, then releases the throw. When released, the discus travels along tangent to the circular spin orbit.

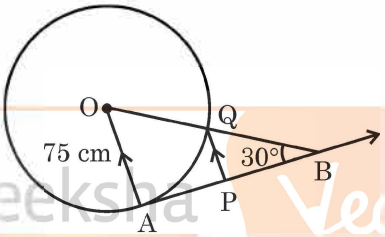

In the given figure, AB is one such tangent to a circle of radius 75 cm. Point O is centre of the circle and $\angle ABO = 30^\circ$. PQ is parallel to OA.

Based on above information :

(a) find the length of AB. **1**

(b) find the length of OB. **1**

(c) find the length of AP. **2**

OR

find the length of PQ.

NURTURING SUCCESS OF EVERY CHILD WWW.DEEKSHALEARNING.COM

Deeksha Vedantu

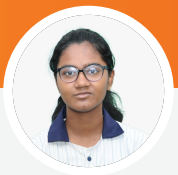

Deeksha's balanced approach to PU and JEE prep, with weekly assessments and dedicated hours, refined my strategy. Supportive teachers and a great learning environment made all the difference.

P Sai Lekhya Deeksha Vedantu Vidyanagar 2022-24 (Science)

★★★★★

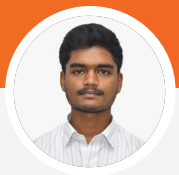

Admission to Deeksha was transformative. The VidyaDaan scholarship enabled my PU studies, while my teachers instilled skills in technology and time management. Confident in my preparation, I aim to clear the CA Foundation exam by 2025.

Shamsudin, Deeksha Vedantu Kengeri 2022-24 (Comm.)

★★★★★

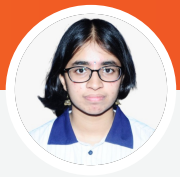

With Deeksha's expert guidance, I effectively balanced JEE and PU preparation, achieving a 99.59 percentile in JEE Main. The weekly tests, model papers, and bite-sized materials were instrumental in mastering PU topics and staying exam-ready.

Neha Prabhu, Deeksha Main Campus 2022-24 (Science)

★★★★★

DEEKSHA campuses

- Deeksha Vedantu, Indiranagar, Bangalore
- Deeksha Vedantu, Main Campus, Bangalore
- Deeksha Vedantu, Yelahanka, Bangalore
- Deeksha Vedantu, Mahalakshmipuram, Bangalore
- Deeksha Vedantu, Vidyanagar (Residential Campus), Bangalore

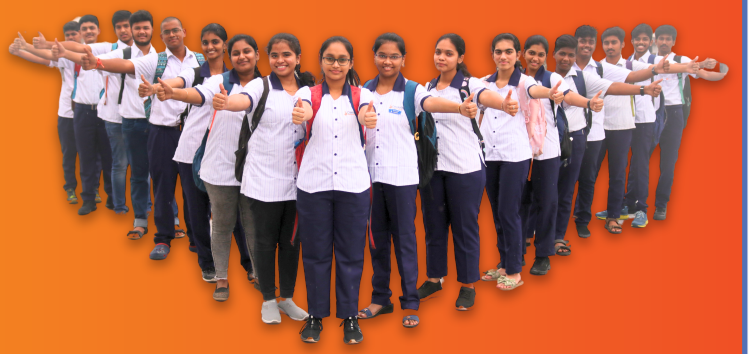

NURTURING **SUCCESS** OF EVERY **CHILD**

EXPLORE dSAT

- Aptitude **Tests**
- Career **Orientation**
- One on One **Counselling**
- Career **Assessment**

1800-102-4109

SCAN here